LEVEL B :- Homework Ch 2
Symmetry - Exercise 2

name .....

1. Draw all the **lines of symmetry** on the shapes or pictures below.

a

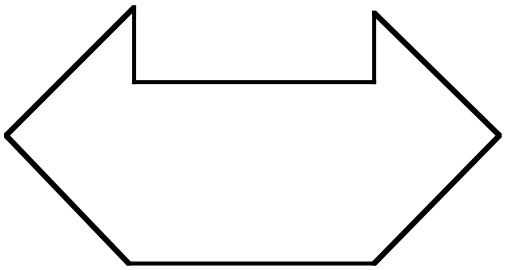

b

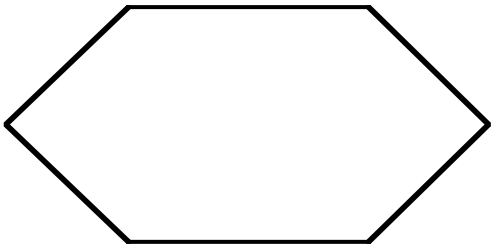

c

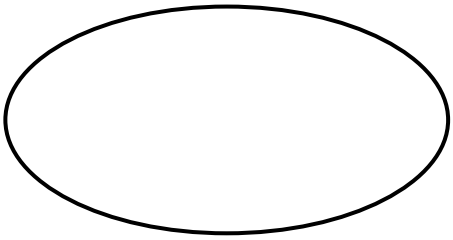

d

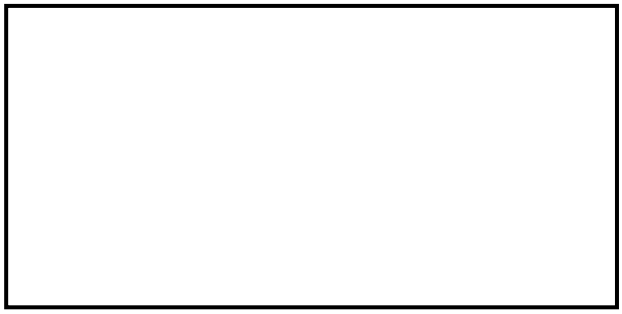

e

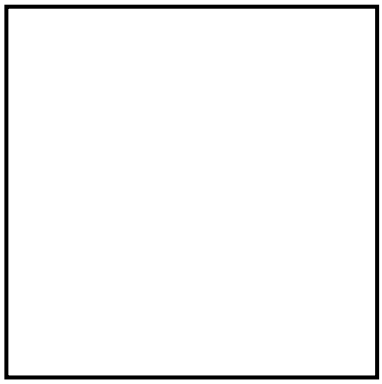

f

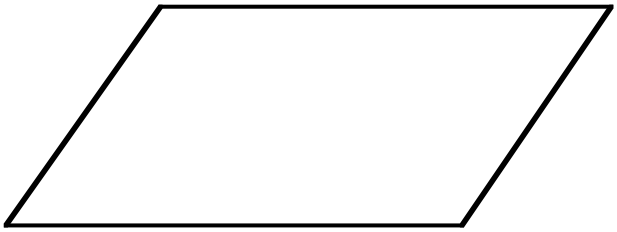

g

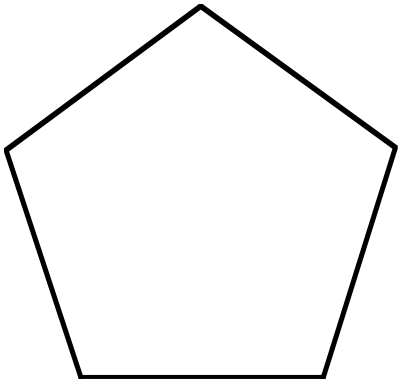

h

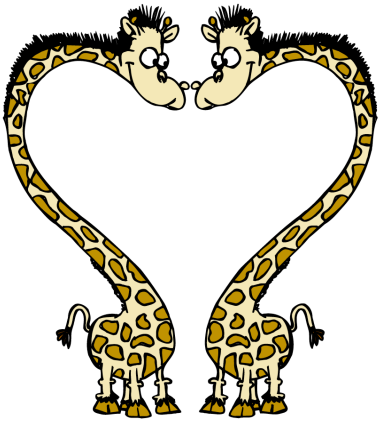

LEVEL B :- Homework Ch 2

Symmetry - Revision Exercise

name .....

1. Colour or shade the shapes which have **symmetry**.

a

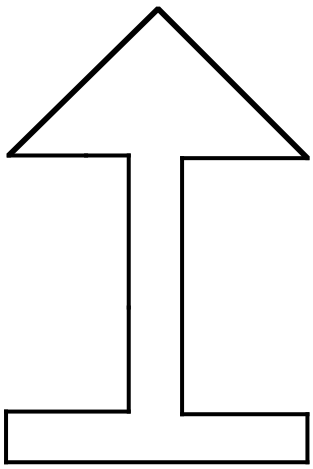

b

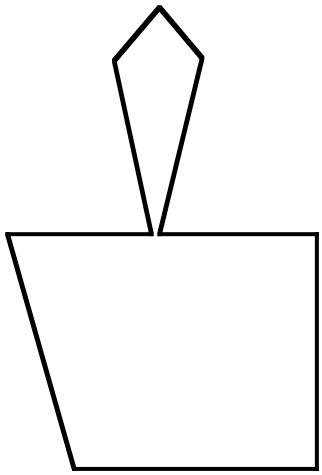

c

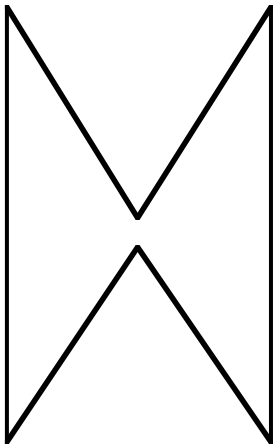

2. Draw all the **lines of symmetry** you can find on the shapes below.

a

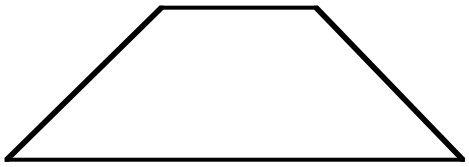

b

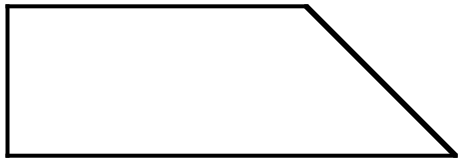

c

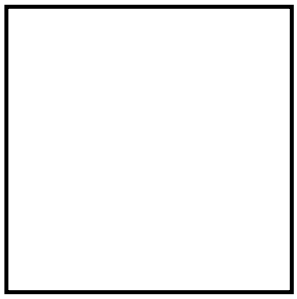

d

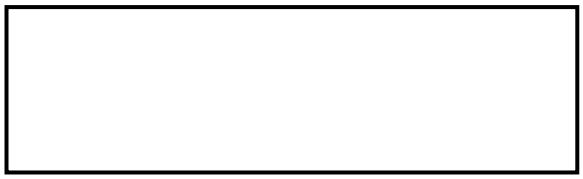

e

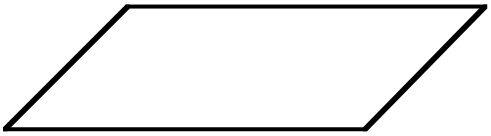

f

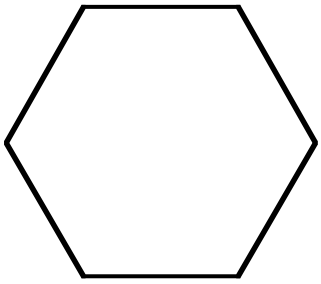